Tiles and Cubes Game Series

Event:
In this game you are given two numbers.
Use them to form a rectangle or square.
Find the total and make as many arrangements as possible
with the same total!
Good luck!

FOR EXAMPLE:

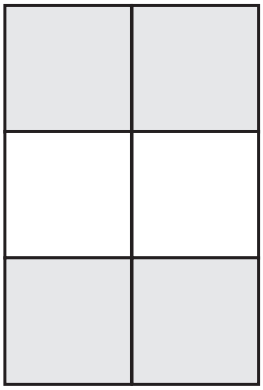

If you pick the numbers 2 and 3, then your
arrangements can look like:

Since the total number of tiles is 6, one of your new arrangements can look like:

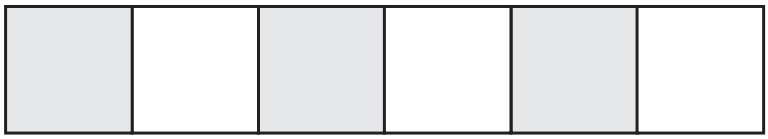

What are the rest?

FIRST TEAM TO MAKE ALL THE ARRANGEMENTS
WINS THE ROUND!

TEAM MEMBERS

_____ _____ _____

Flagway Game 2006, © The Young People's Project **Patent# 5,420,542**

Tiles and Cubes Game Series:

Game 1

Numbers:

Total number of tiles to use: _____

Total number of arrangements: _____

Numbers:

Total number of tiles to use: _____

Total number of arrangements: _____

Numbers:

Total number of tiles to use: _____

Total number of arrangements: _____

Numbers:

Total number of tiles to use: _____

Total number of arrangements: _____

Numbers:

Total number of tiles to use: _____

Total number of arrangements: _____

Draw your arrangments in the grid on the next page.

Flagway Game 2006, © The Young People's Project **Patent# 5,420,542**

APPLICATION

Use traditional mathematical symbols and numbers
to represent your arrangements

Can you identify the factors of your numbers?

factor x factor = product

First Number:

Second Number:

Third Number:

REPORT OUT TO CLASS

Flagway Game 2006, © The Young People's Project **Patent# 5,420,542**